Name:_____

All About Shapes

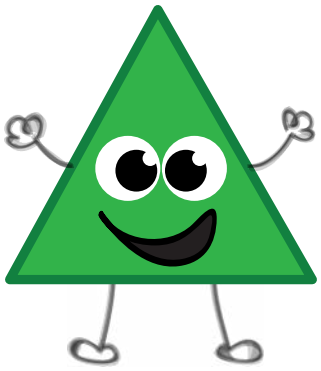

Hi! I am a

triangle

1

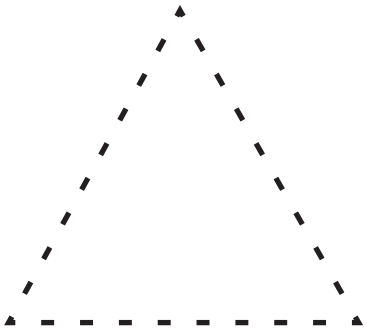

Trace the shape.

2

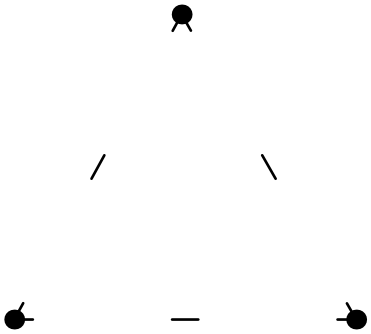

Connect the dots.

3 Draw the shape.

A triangle has 3 sides and 3 angles.

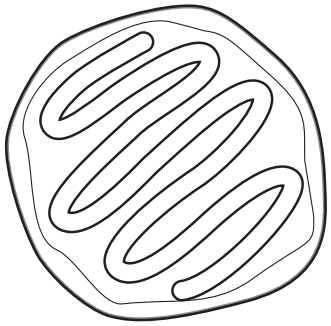

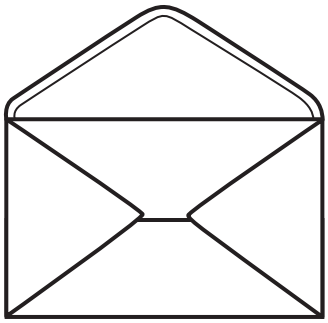

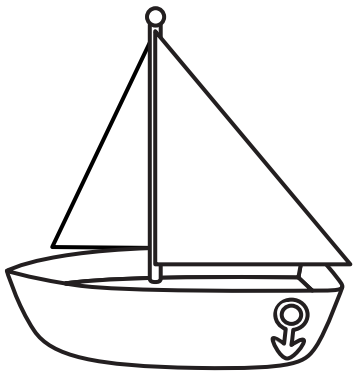

Find and color the triangle shapes.

Copyright www.myteachingstation.com Early Childhood Educational Resources

my Teaching Station